Birches First School

Believe, Grow, Succeed

School Closure Home Learning

Year 3 Daily Tasks

Date: 27.3.20

Maths

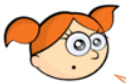

Alex

$306 + 300 = 906 - 300$

Is she correct?

Explain how you know.

Teddy starts with the number 356
He adds a multiple of 100
His new number is greater than 500 but less than 800
Complete the table.

Numbers he couldn't have added	Numbers he could have added

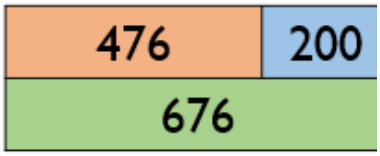

Complete the scenarios so they match the bar model.

Ron has _____ altogether.
He spends _____ and has £476 pounds left.
Jack has _____
Eva has £200
They have _____ altogether.
Amir has £200 more than Rosie.
Amir has _____
Rosie has _____

English

TASK: **Write a character description for a troll or a setting description for a castle. Try and include the skills you have been practising this week.**

Reading

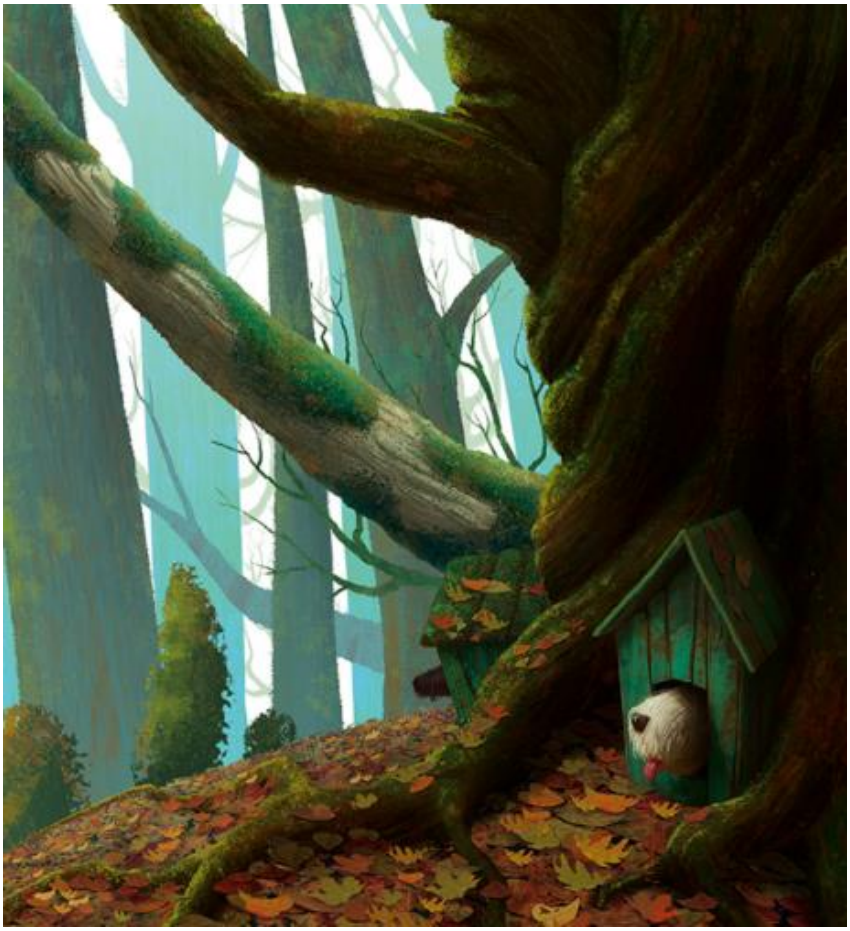

Use your imagination to come up with answers to the questions about the picture below:

1) Why does Toby live at the foot of a tree?
2) Why do they live in a forest?
3) Who else lives there with him?
4) What do you think it's like living in a forest?
5) What do these dogs get up to?
6) Where are their owners?
7) Who built their houses?